AP Physics C Lab #20 – Ohmic and Non-Ohmic Materials

Name _____

Grade _____

In the space below sketch a V vs I graph for each station and indicate if the item is ohmic or non-ohmic.

1)

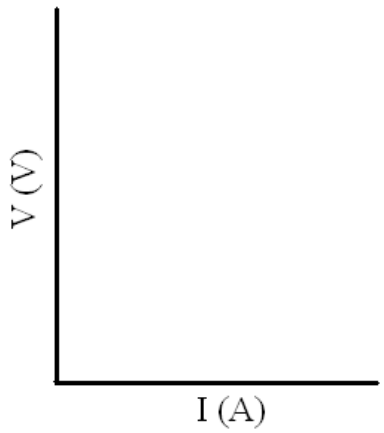

Carbon Resistor

Ohmic _____

Non-Ohmic _____

4)

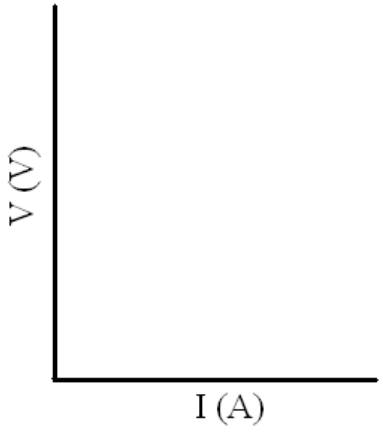

Light Bulb

Ohmic _____

Non-Ohmic _____

2)

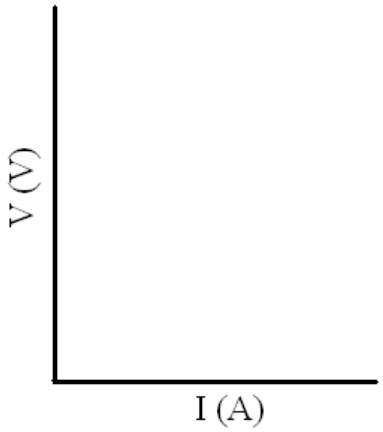

Cement Power Resistor

Ohmic _____

Non-Ohmic _____

5) LED

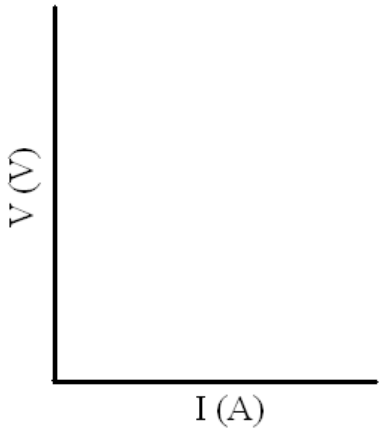

Ohmic _____

Non-Ohmic _____

3)

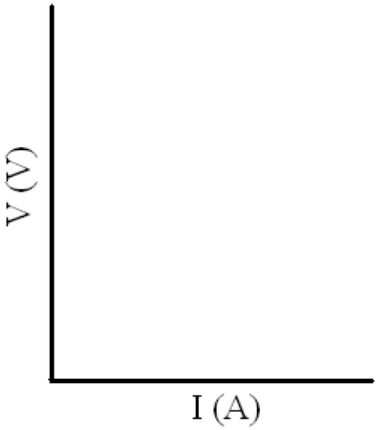

Coil of Wire

Ohmic _____

Non-Ohmic _____